Name Period _____ Date _____

QUIZ 6-7B

1. Square tiles are placed in a pattern below.

Step 1	Step 2	Step 3	Step 4
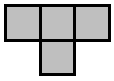	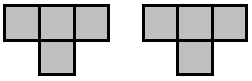	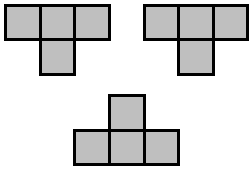	

   a. Draw step 4.

   b. Complete the table.

Step # (*x*)	1	2	3	4	5
# of squares (*y*)					

   c. Write a rule for the pattern.

   d. How many square tiles are in step 50?

2. Zain is riding his electric scooter. He rides it at a constant rate for 3 hours and travels 54 kilometers.

   a. Complete the table.

Time in hours (*t*)	3	1	2	0.5		
Distance in kilometers (*d*)					27	45

   a. Write an equation that relates distance and time.

   b.

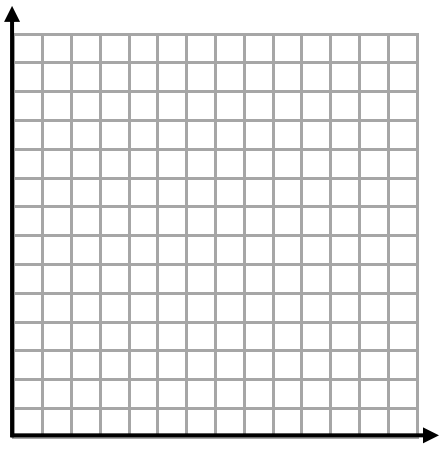

Draw a graph to represent the data.

Name Period _____ Date _____

QUIZ 6-7B
Continued

3. Two music companies stream music at different prices.

Music Mania 4 songs for $6	Streaming Songs Inc. 8 songs for $10

a. Complete the table for each.

Music Mania	
Quantity (x)	**Cost in $ (y)**
5	
10	
1	
2	
3	

Streaming Songs Inc.	
Quantity (x)	**Cost in $ (y)**
8	
4	
1	
2	
3	

b. Write a rule for each.

Music Mania: _____ Streaming Songs Inc: _____

a.

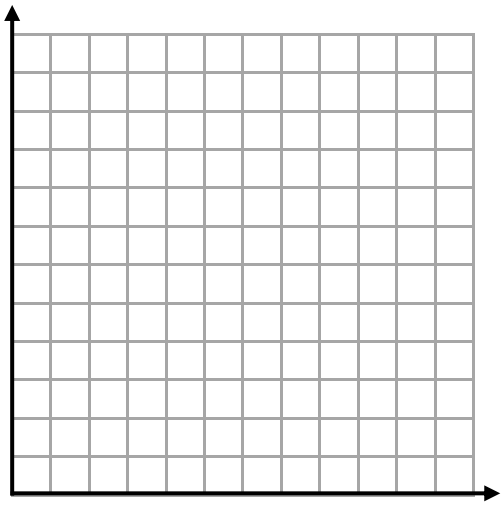

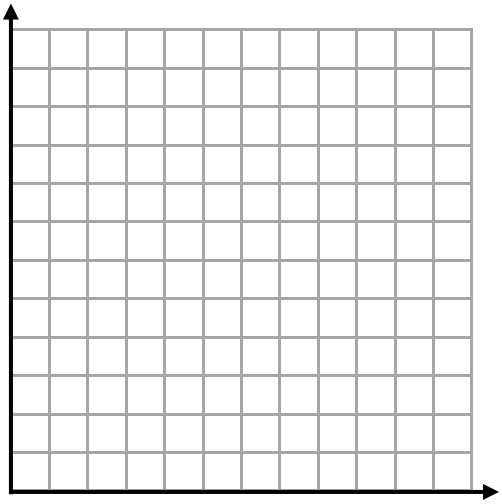

Complete a graph for each, including a title and labels.

b. Which company has a lower unit price? Explain.