Name _____ Period _____ Date _____

QUIZ 6-7A

1. Square tiles are placed in a pattern below.

Step 1	Step 2	Step 3	Step 4
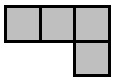	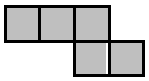	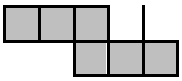	

   a. Draw step 4.

   b. Complete the table.

Step # (*x*)	1	2	3	4	5
# of squares (*y*)					

   c. Write a rule for the pattern.

   d. How many square tiles are in step 50?

2. Gloria is riding her electric scooter. She rides it at a constant rate for 4 hours and travels 64 kilometers.

   a. Complete the table.

Time in hours (*t*)	4	2	1	3		
Distance in kilometers (*d*)					8	24

   b. Write an equation that relates distance and time.

   c.

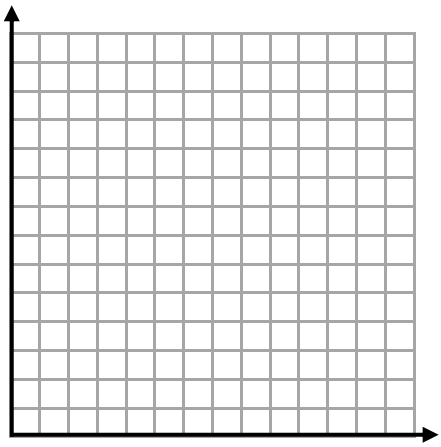

Draw a graph to represent the data. Be sure to label the graph and scale axes.

Name _____ Period _____ Date _____

QUIZ 6-7A
Continued

3. Two music companies stream music at different price rates.

Music Mania 4 songs for $6	Streaming Songs Inc. 8 songs for $10

a. Complete the table for each.

Music Mania	
Quantity (x)	**Cost in $ (y)**
4	
8	
1	
2	
3	

Streaming Songs Inc.	
Quantity (x)	**Cost in $ (y)**
8	
4	
1	
2	
3	

b. Write a rule for each.

Music Mania: _____ Streaming Songs Inc: _____

c.

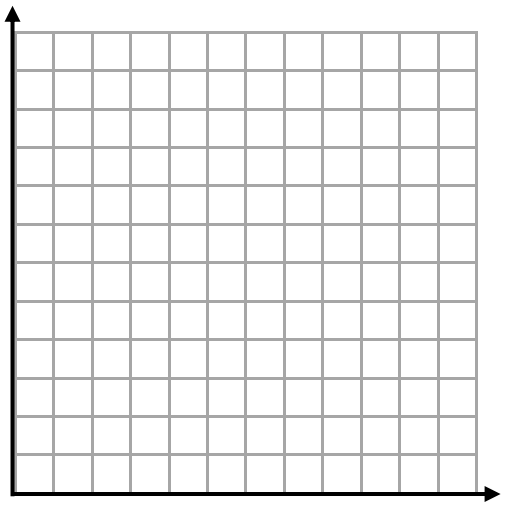

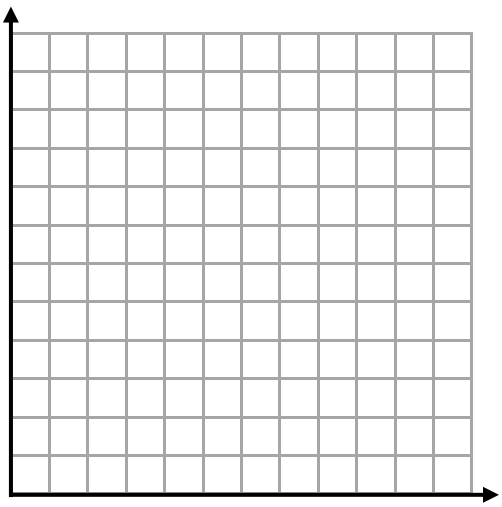

Complete a graph for each, including a title and labels.

d. Which company has a lower unit price? Explain.